Name: _____ Date: _____

Addition with in 10(Picture Based)

Draw extra flowers to help solve the equation

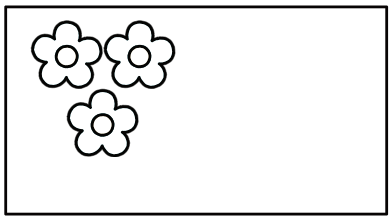

3+2=___

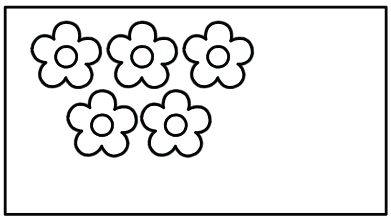

5+3=___

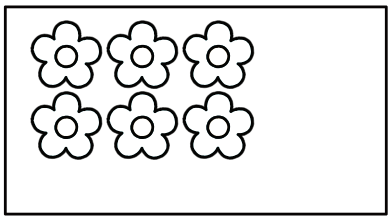

6+4=___

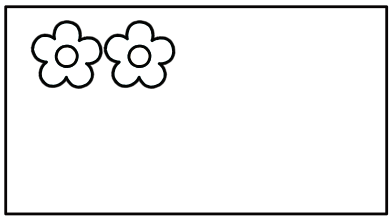

2+5=___

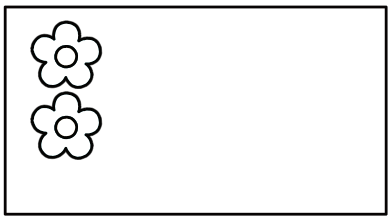

2+8=___

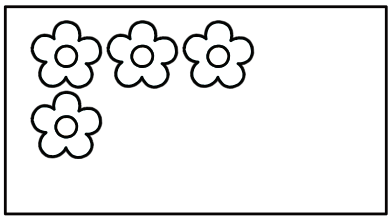

4+3=___

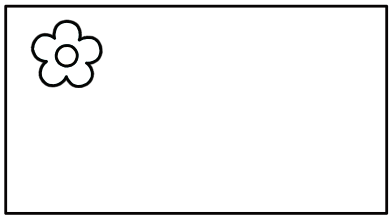

1+5=___

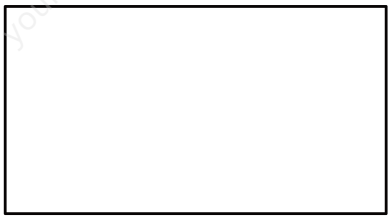

0+9=___

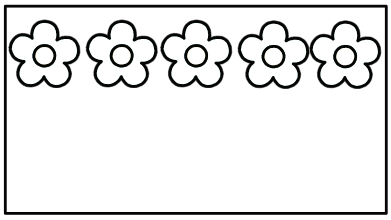

5+5=___

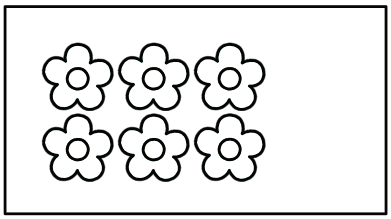

6+1=___

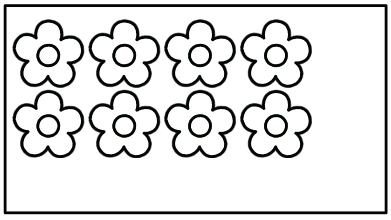

8+0=___

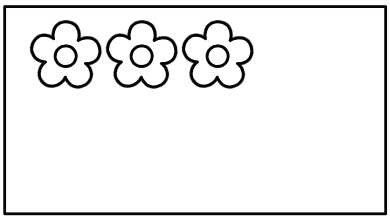

3+5=___

yourpatron.com