Name: _____ Date: _____

Addition with in 20 (Picture Based)

Draw extra fish to help solve the equation

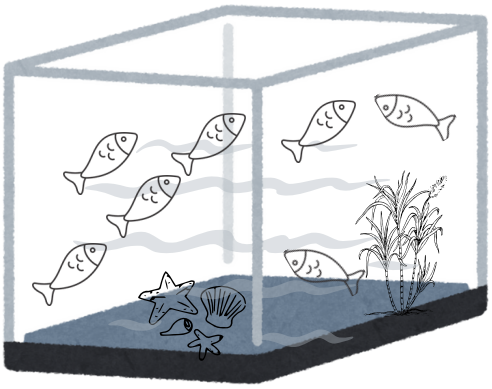

7 + 10=___

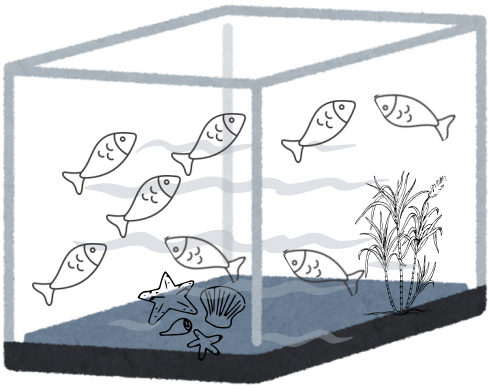

8 + 8=___

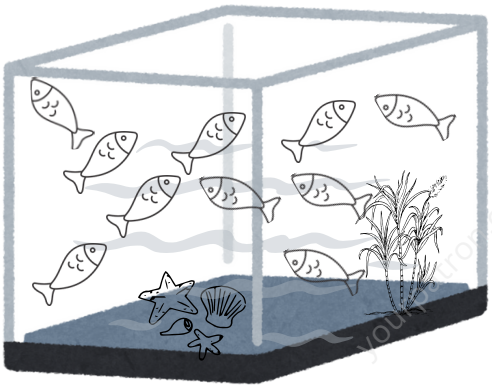

10 + 10=___

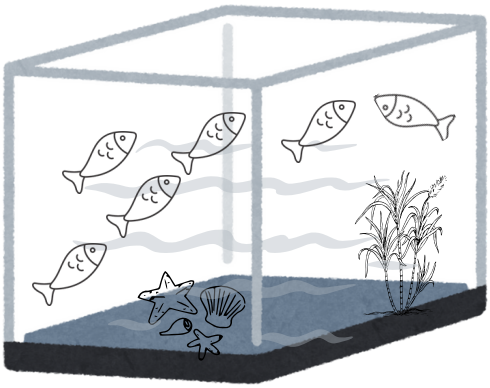

6 + 8=___

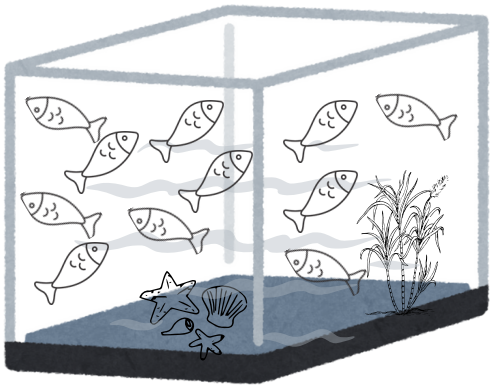

11 + 6=___

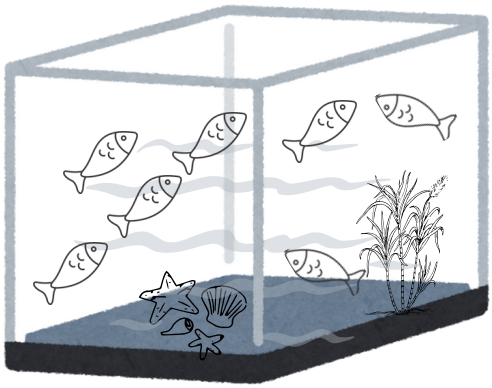

7 + 6=___

yourpatron.com