Name: _____ Date: _____

Subtraction within 20 (Picture Based)

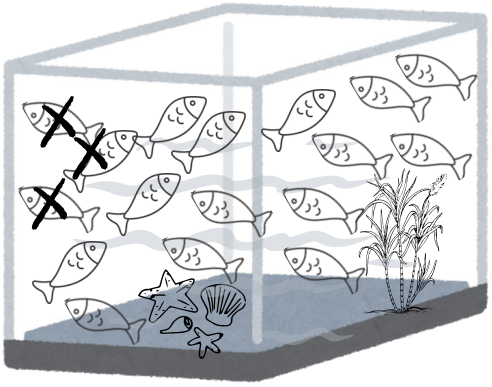

Cross off the fish to help solve the equation

17 -

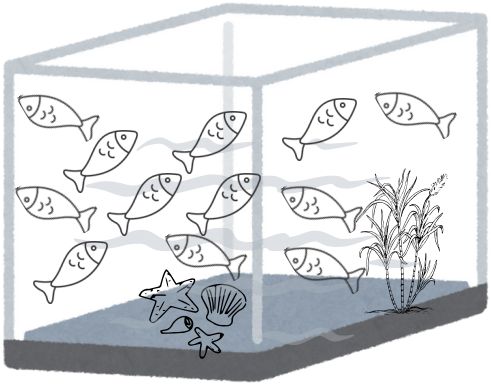

3= 14

12 - 8=___

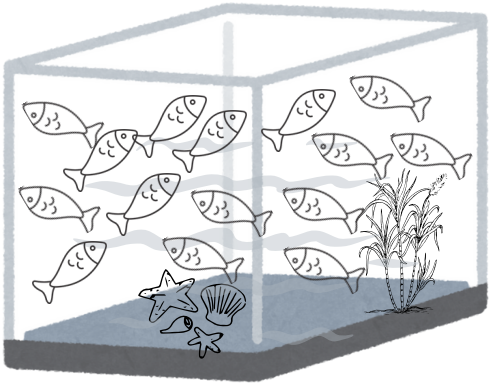

15 - 6=___

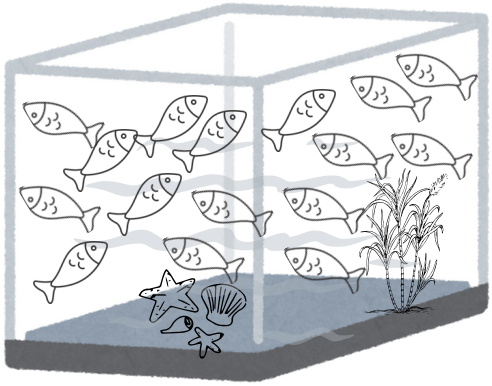

16 - 1=___

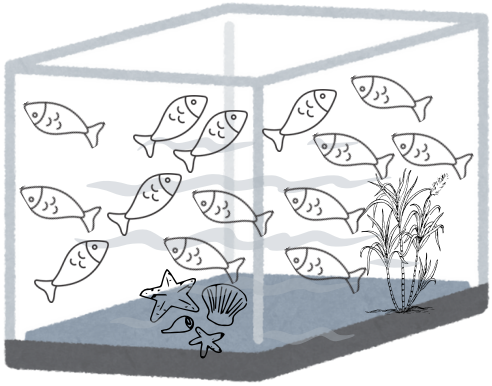

14 - 7=___

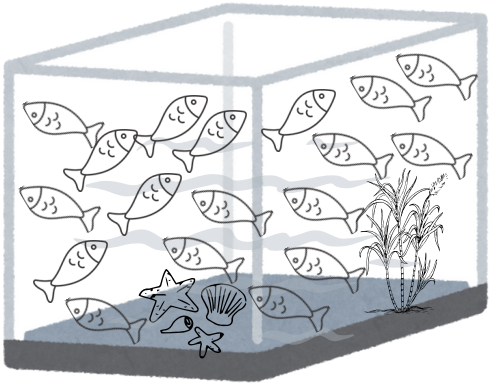

18 - 4=___

yourpatron.com