Name: _____ Date: _____

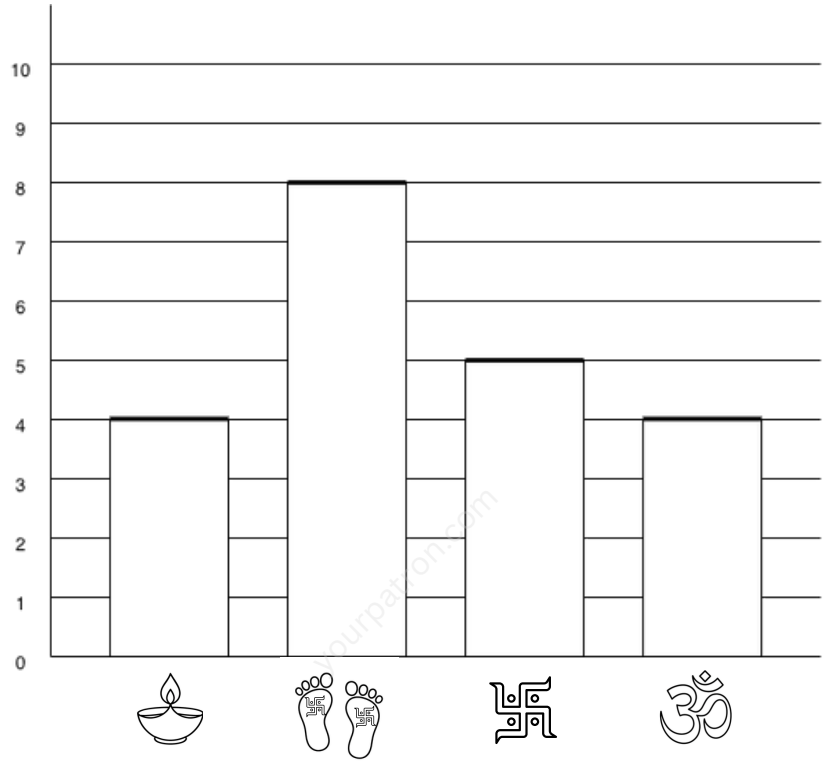

count the items from bar graph and complete the table

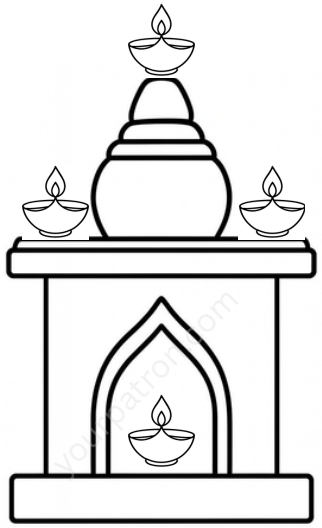

Colour the Hatri and answer the questions

- How many are there?_____
- Which item has the greatest number?_____
- which 2 items are equal in numbers?_____
- How many items are + altogether?_____
- True or False: There are 8 . _____

How many Diyas on Hatri?

yourpatron.com