Name: _____ Date: _____

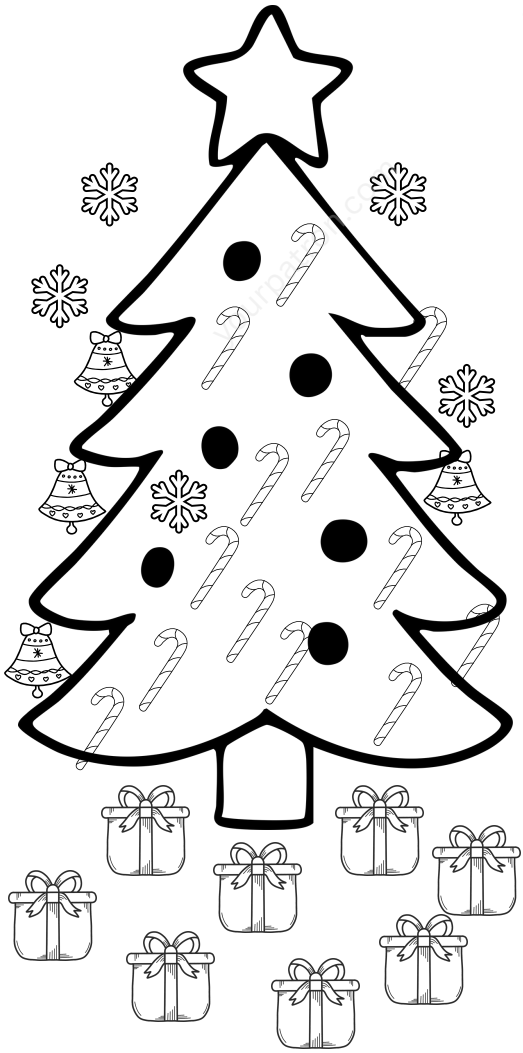

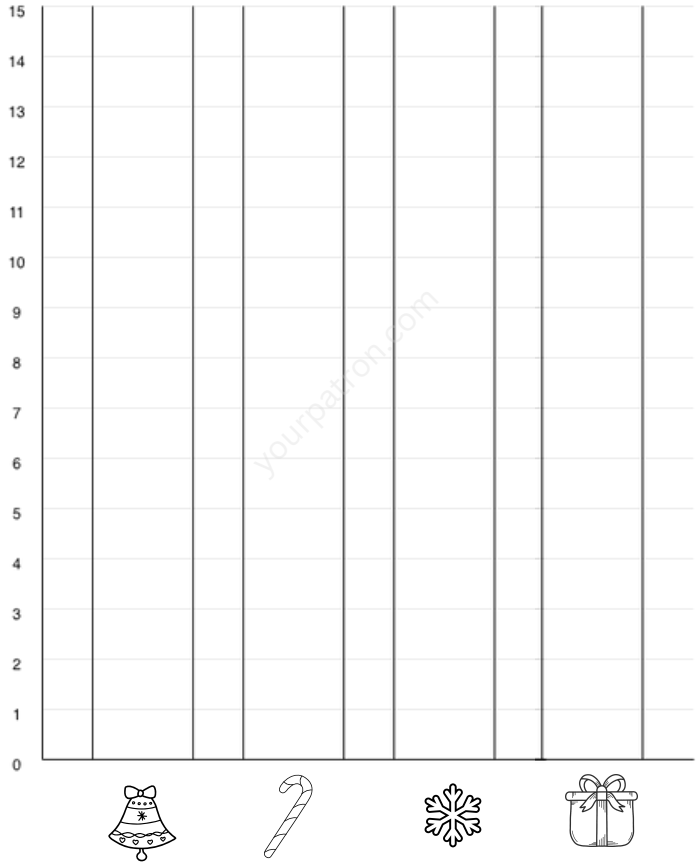

Count the ornaments on the christmas tree and fill in the table and colour the bar graph

Answer the Questions

- How many 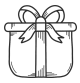 are there?_____
- Which item has the greatest number?_____
- How many more 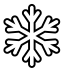 than 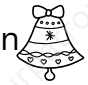 are there?_____
- How many items are 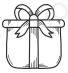 + 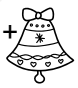 altogether?_____
- True or False: There are 10 gifts._____

yourpatron.com