Name: _____ Date: _____

Christmas Bar Graph

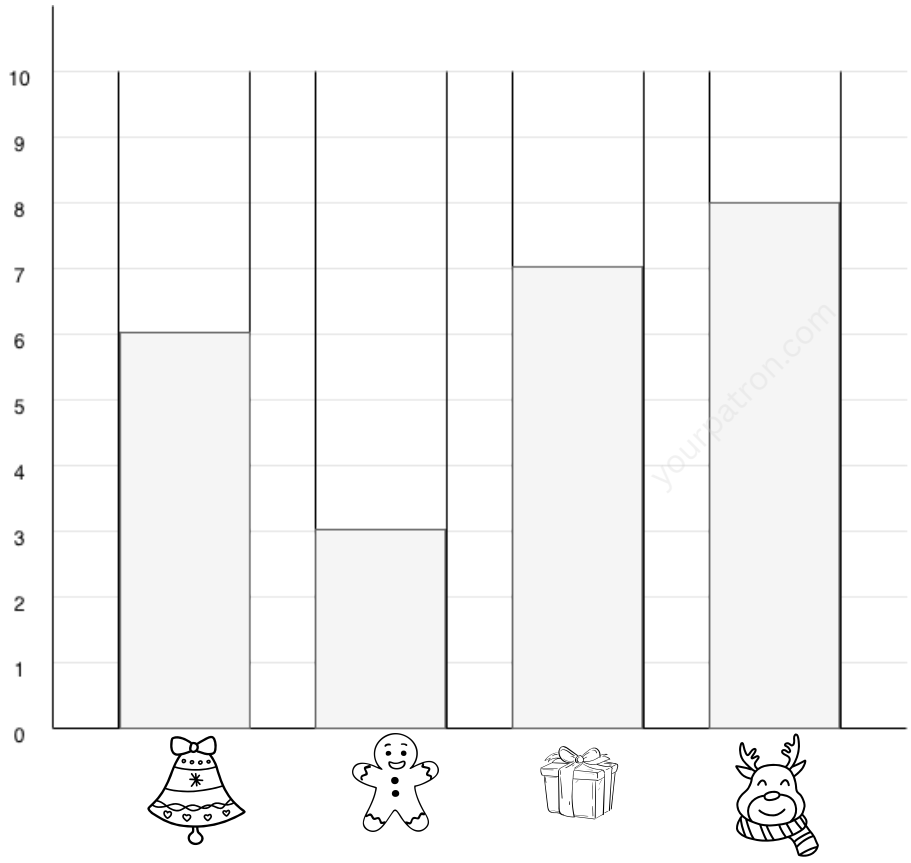

Read the Bar Graph and Fill in the Table.

Answer following questions

- How many 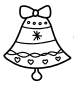 are there?_____
- Which item has the greatest number?_____
- How many more erasers than pencils are there?_____
- How many items are 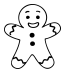 + 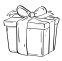 altogether?_____
- True or False: There are 10 gifts._____

yourpatron.com