Name: _____

Date: _____

Read the Bar Graph -1

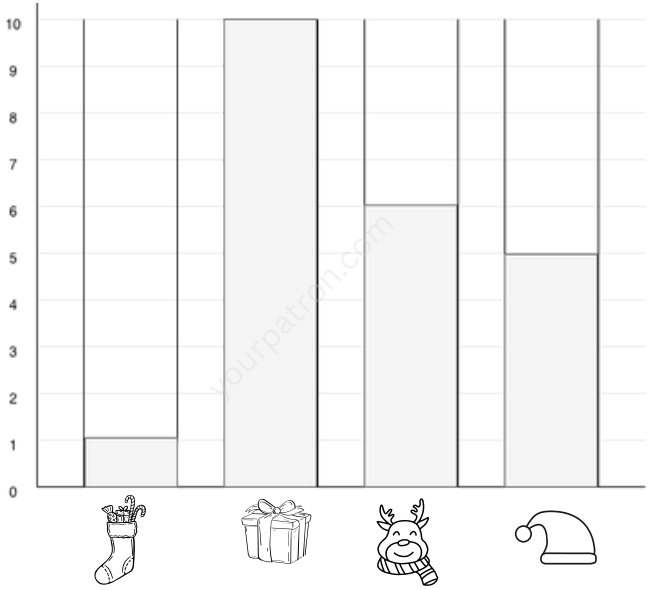

Answer the Questions

- How many 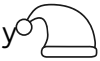 are there?_____
- Which item has the greatest number?_____
- How many fewer 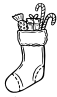 than 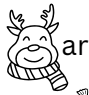 are there?_____
- How many more 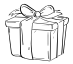 than 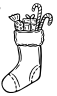 ?_____
- True or False: There are 10 gifts._____

Read the Bar Graph -2

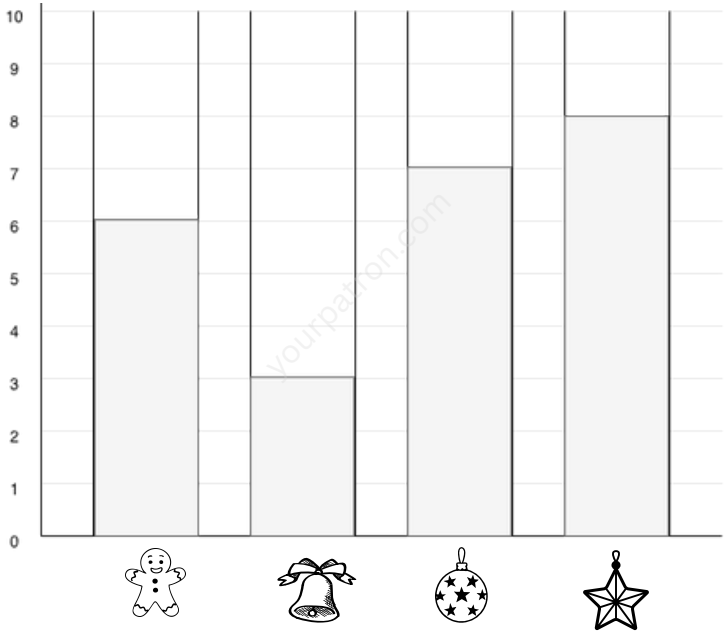

Answer the Questions

- How many 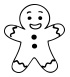 are there?_____
- Which item has the greatest number?_____
- How many more 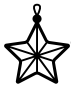 than 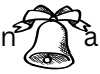 are there?_____
- How many items are 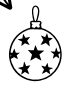 + 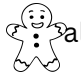 altogether?_____
- True or False: There are 10 bells ._____

yourpatron.com