Name: _____ Score: _____

Date: _____

Fractions

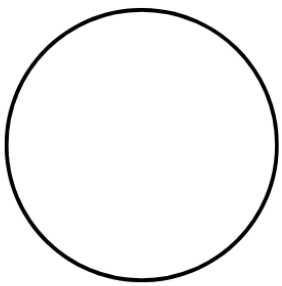

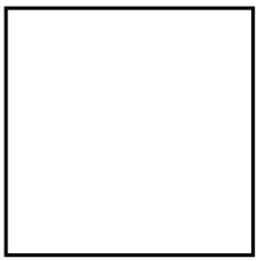

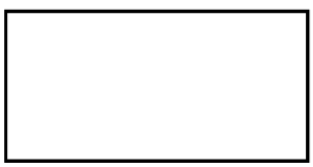

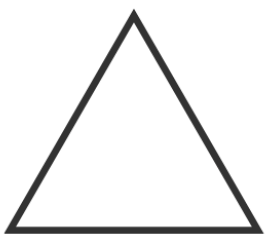

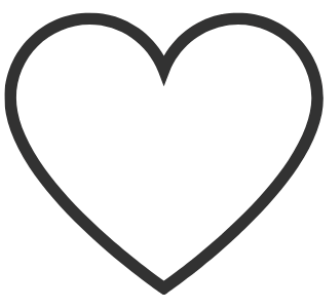

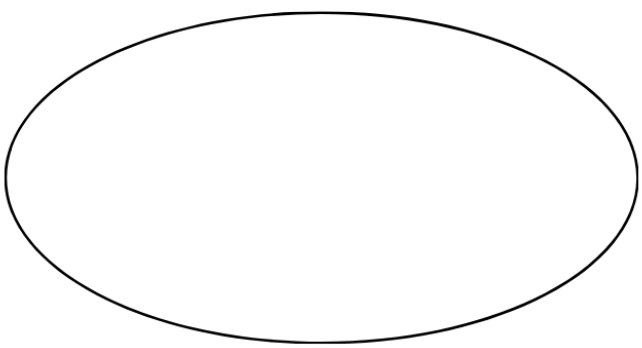

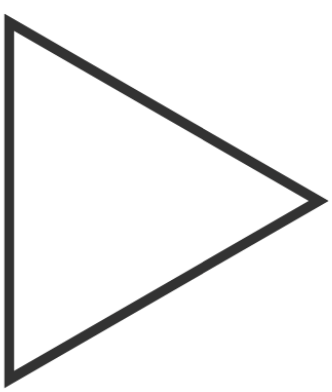

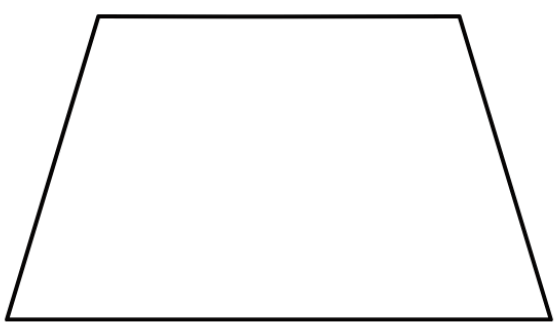

Divide the shape into 2 equal parts

Answers

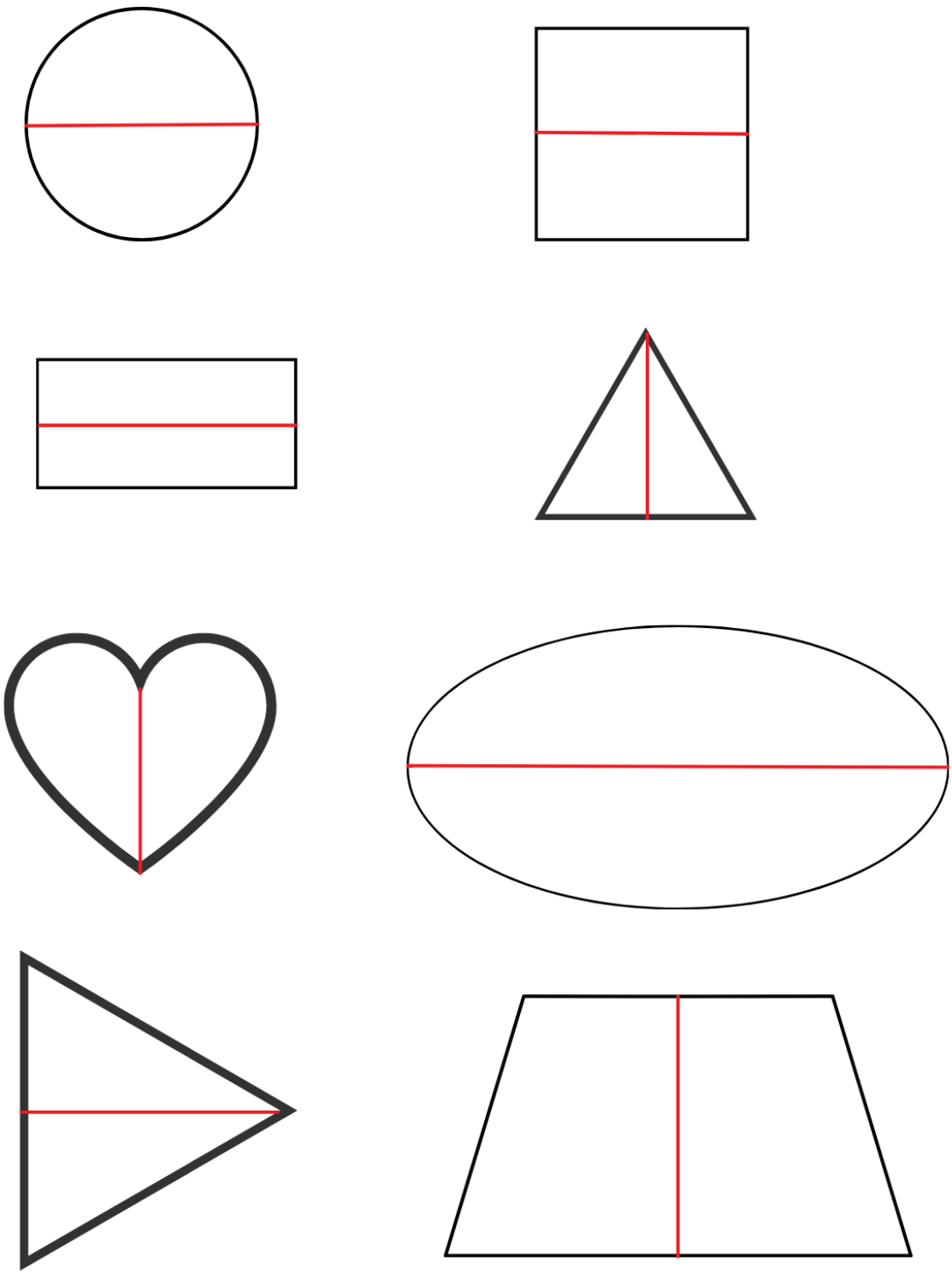

Divide the shape into 2 equal parts