Name:

Telling Time

Draw hour and minute hands for the given time.

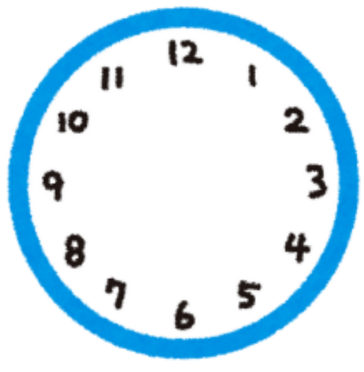

08:30

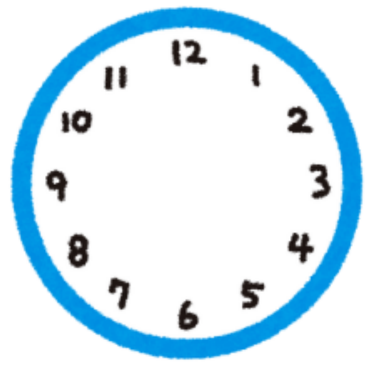

02:30

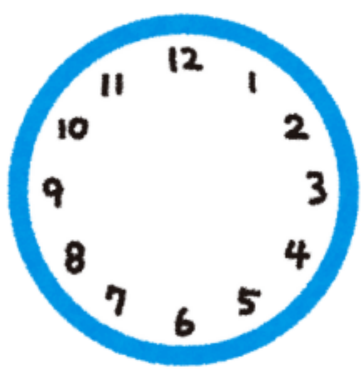

11:30

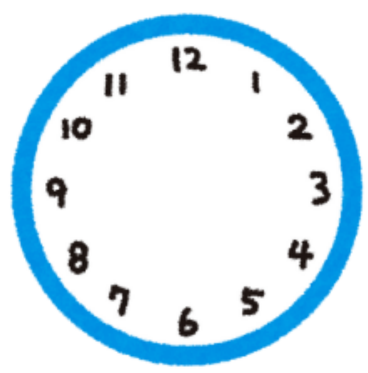

01:30

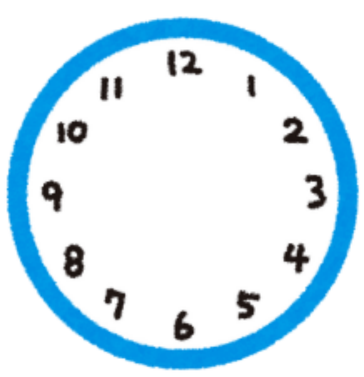

06:00

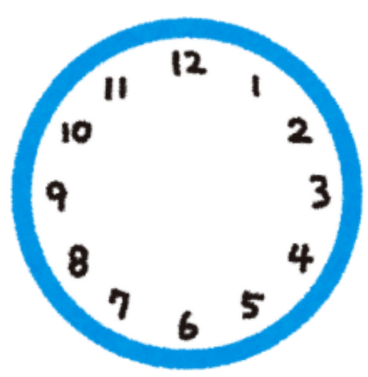

4:30

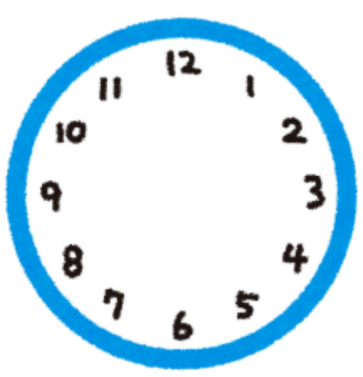

07:30

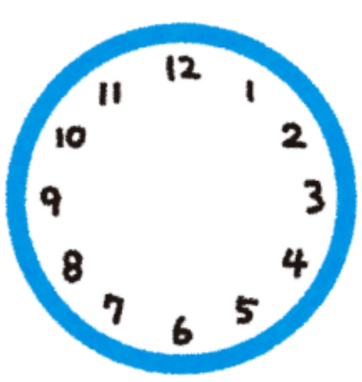

05:00

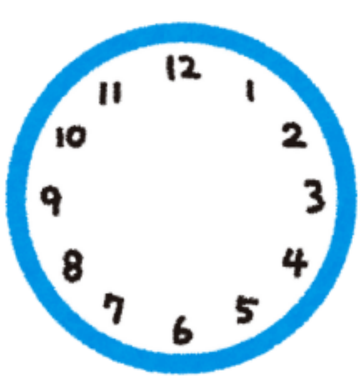

10:30

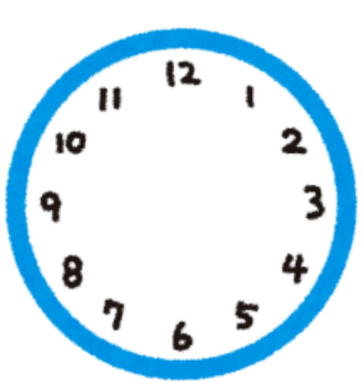

06:30

yourpatron