





Name _____

Date _____

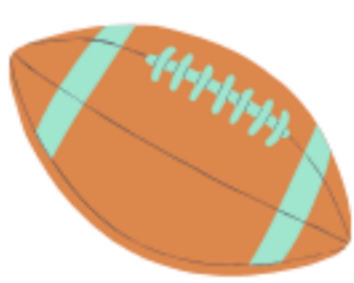

ADDITION TO 5



Count the pictures. Add and write the correct sum in the box.

 $+$  $=$

 $+$  $=$

 $+$  $=$

 $+$  $=$

 $+$  $=$