Name _____ Date _____

ADDITION TO 15

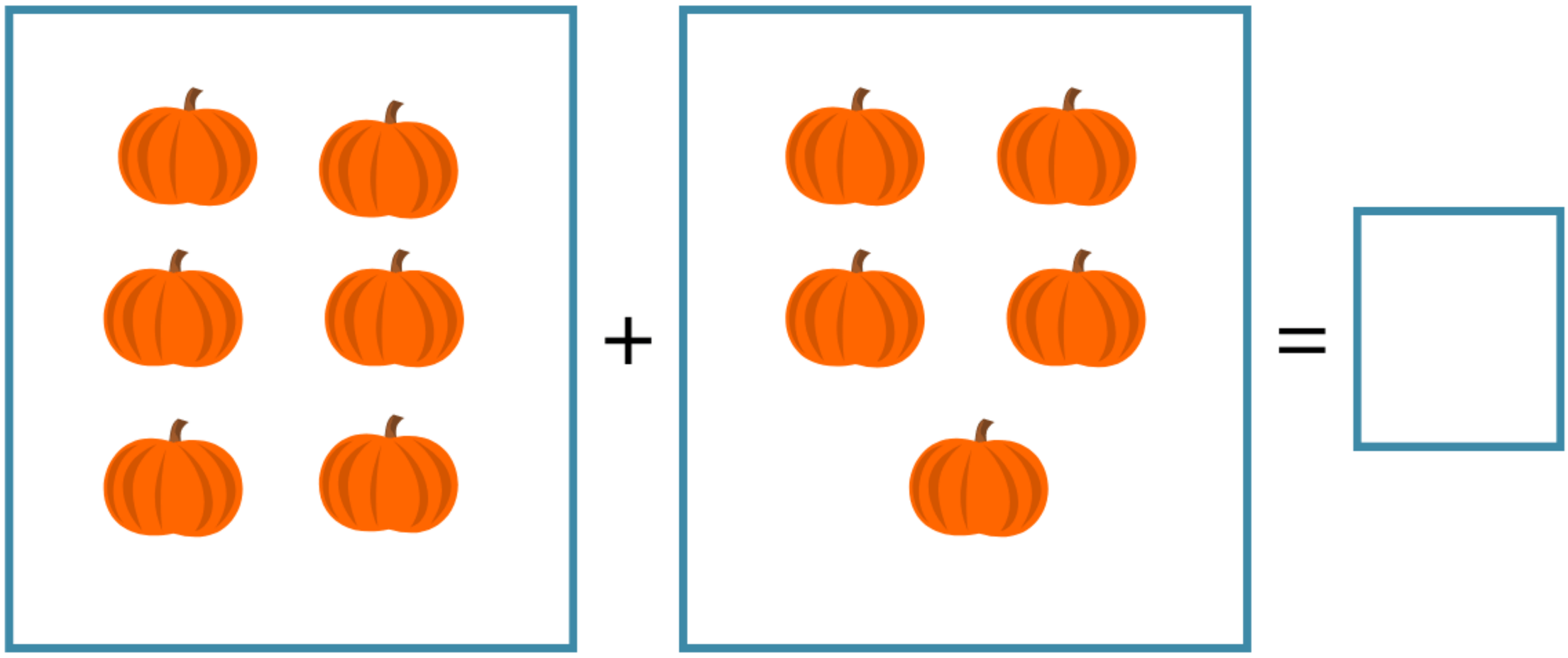

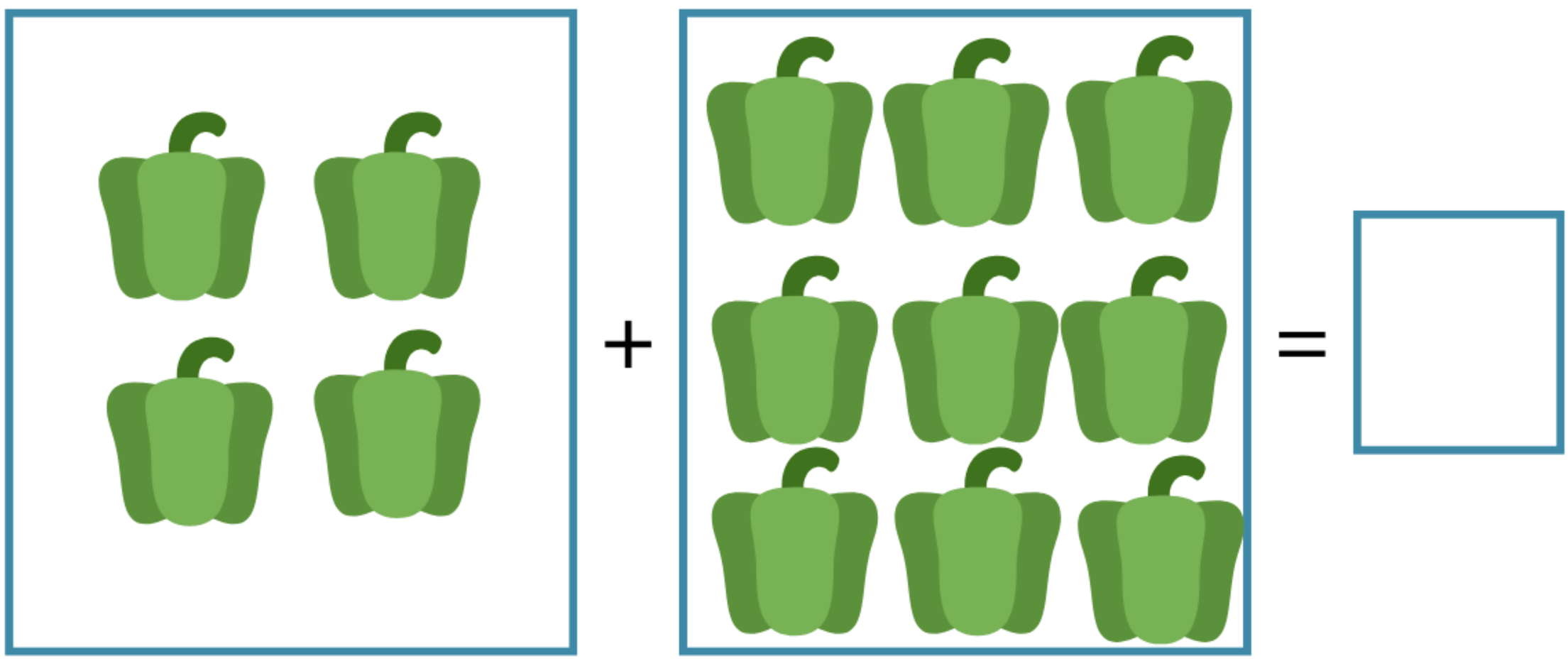

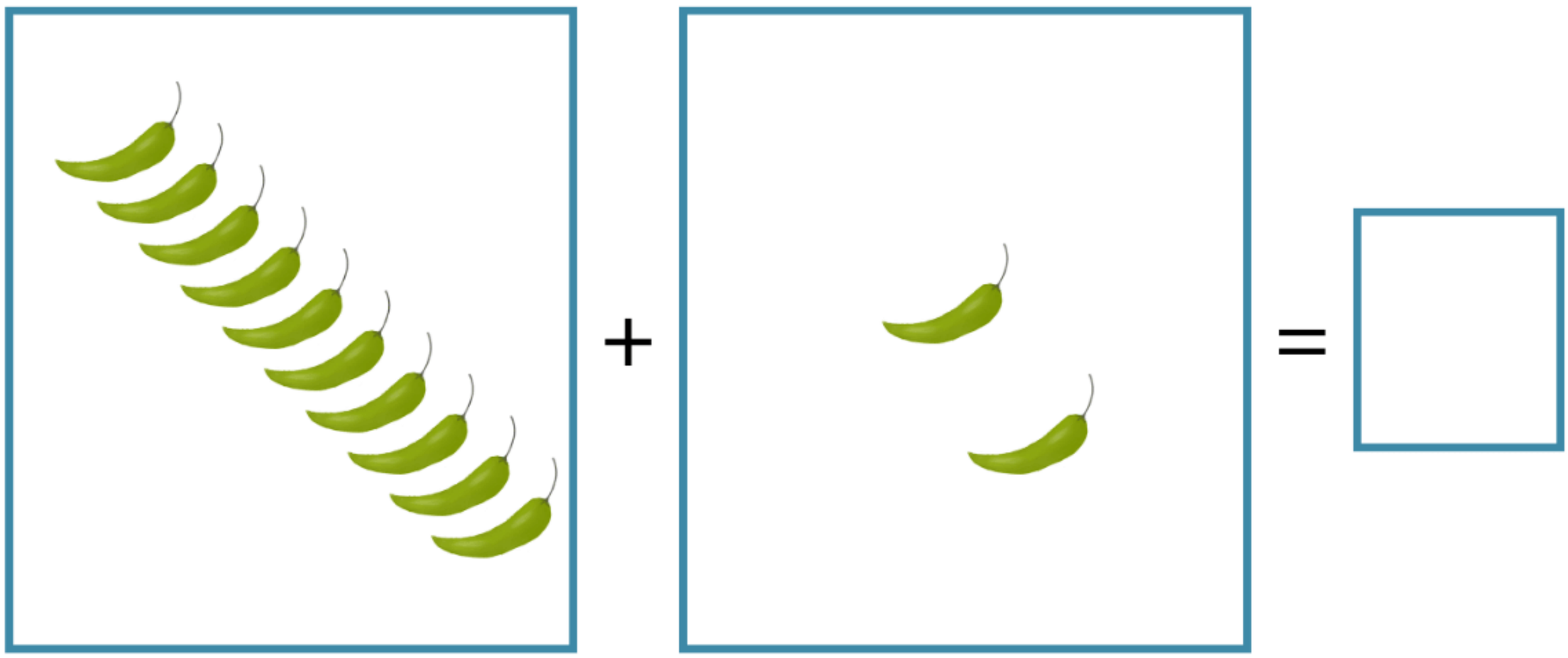

Count the pictures. Add and write the correct sum in the box.

yourpatron